NAME _____ DATE _____ PERIOD _____

Lesson 2 Homework Practice

Volume of Triangular Prisms

Find the volume of each prism. Round to the nearest tenth if necessary.

1.

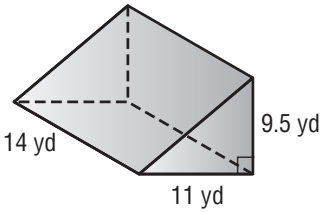

2.

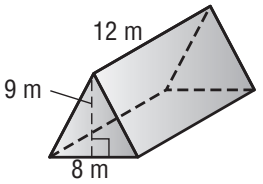

3.

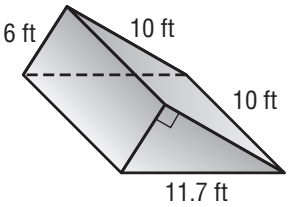

4.

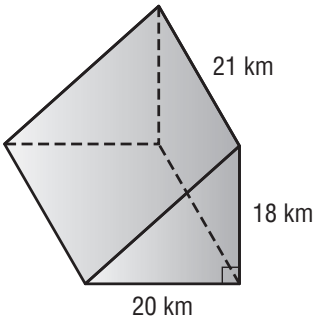

5.

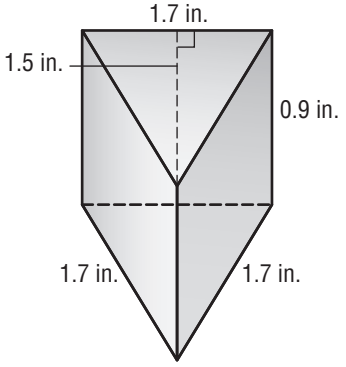

6.

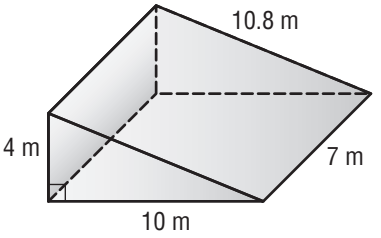

7.

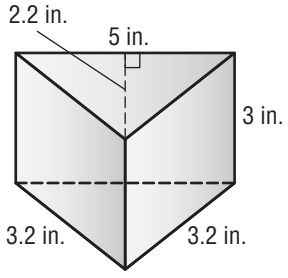

8.

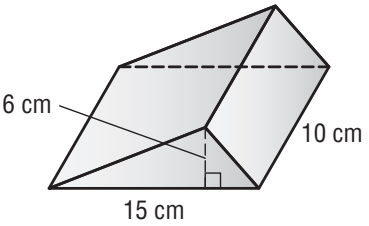

9.

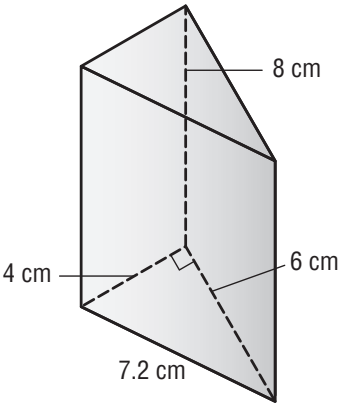

10. **WEDGE** The base of a triangular door wedge has an area of 55 square centimeters. The height of the wedge is 5 centimeters. Find the volume of the door wedge.

11. **GAME** A wooden peg game in the shape of a triangular prism is 2 inches tall. The triangle has a base of 12 inches and a height of 9 inches. Find the volume of the game.

Copyright © The McGraw-Hill Companies, Inc. Permission is granted to reproduce for classroom use.