NAME _____ DATE _____ PERIOD _____

Enrich

Modeling Division of Fractions on a Ruler

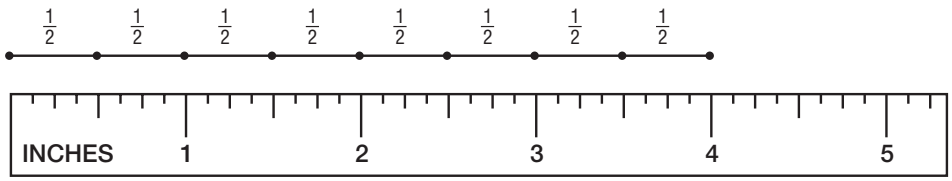

How many half-inch lengths are in 4 inches? When you look at a ruler, it is easy to see that the answer is 8.

So, this diagram is also a model for the division $4 \div \frac{1}{2} = 8$.

Write the division that is modeled in each diagram.

1.

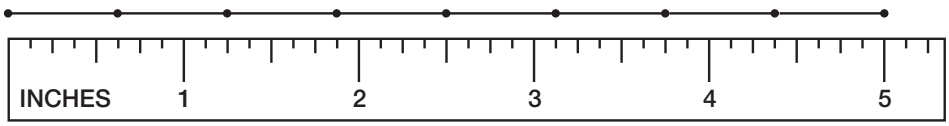

2.

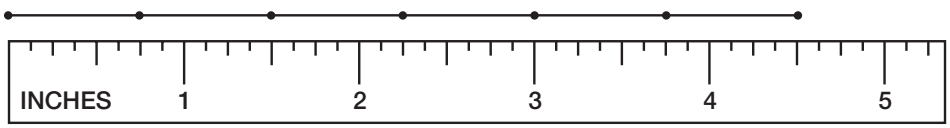

3.

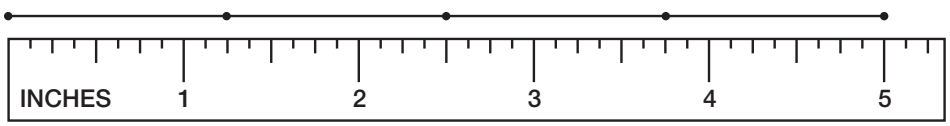

4.

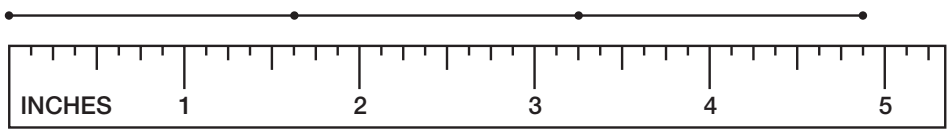

5.

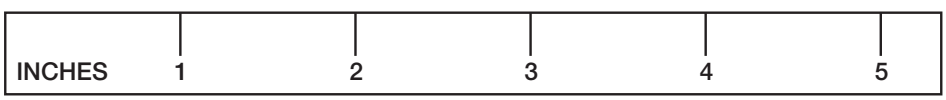

Use the ruler below. Create a model for the division $4\frac{2}{3} \div \frac{2}{3} = 7$.

Copyright © Glencoe/McGraw-Hill, a division of The McGraw-Hill Companies, Inc.