NAME _____ DATE _____ PERIOD _____

Lesson 5 Homework Practice

Interpret Line Graphs

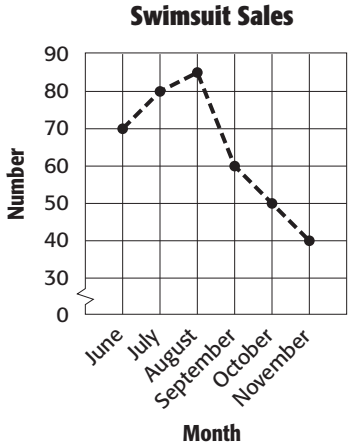

SPORTS For Exercises 1–3, use the graph at the right.

1. Describe the change in the number of swimsuits sold.

2. Predict the number of swimsuits sold in December. Explain your reasoning.

3. Predict the number of swimsuits sold in May. How did you reach this conclusion?

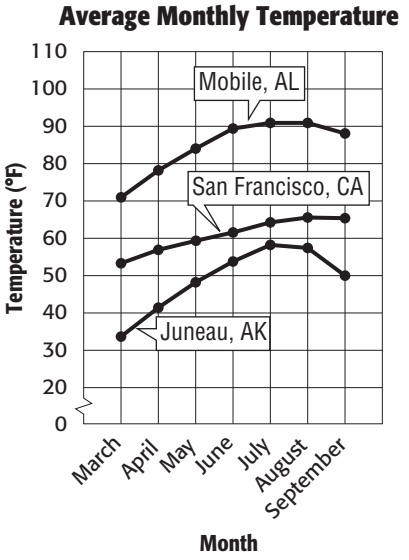

WEATHER For Exercises 4–7, use the graph at the right.

4. Predict the average temperature for Juneau in February.

5. Predict the average temperature for Mobile in October.

6. What do you think is the average temperature for San Francisco in October?

7. How much colder would you expect it to be in Juneau than in Mobile in October?

BASEBALL For Exercises 8–9, use the table that shows the number of games won by the Florida Gators men's baseball team from 2002 to 2007.

Florida Gators Baseball Statistics						
Year	2002	2003	2004	2005	2006	2007
Games Won	46	37	43	48	28	29

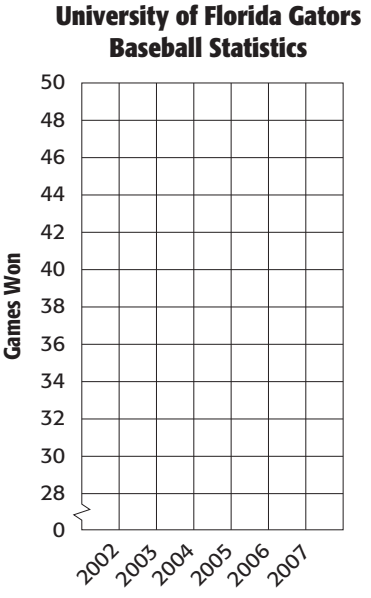

8. Make a line graph of the data.

9. In what year did the team have the greatest increase in the number of games won?

Copyright © The McGraw-Hill Companies, Inc. Permission is granted to reproduce for classroom use.